Year 2

Multiplication

Name _____

1 Complete the sentences.

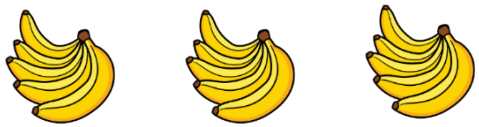

There are _____ equal groups of 5 bananas.

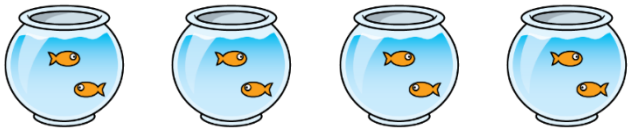

There are _____ equal groups of _____ fish.

2

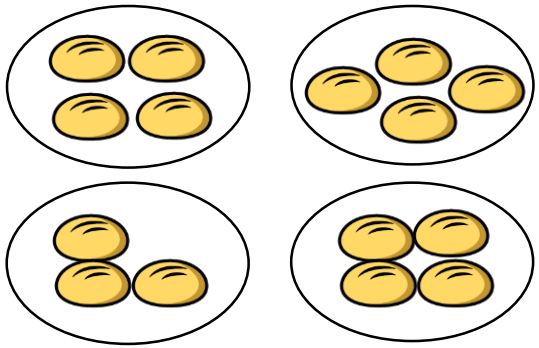

Tick the group that is **not** equal to the others.

3

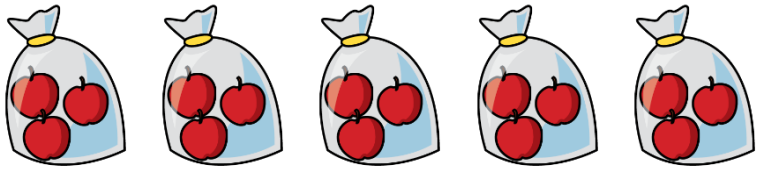

Complete the addition sentence to work out how many apples in total.

$$\boxed{3} + \boxed{} + \boxed{} + \boxed{} + \boxed{} = \boxed{}$$

Complete the multiplication sentence to work out how many applies in total.

$$\boxed{} \times \boxed{3} = \boxed{}$$

4 Complete the bar model to show $7 \times 5 =$

_____						
5	5	5	___	___	___	___