Year 4

Comparing fractions (1)

Name _____

1 Complete the sentence using **greater** or **less** to compare the fractions.

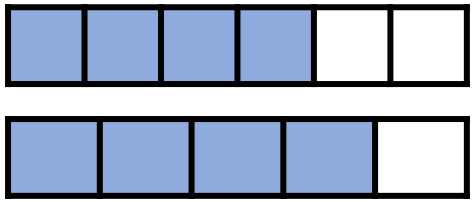

$\frac{4}{6}$ is ___less___ than $\frac{4}{5}$

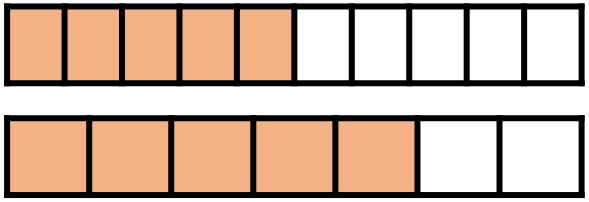

$\frac{5}{10}$ is ___less___ than $\frac{5}{7}$

2 Complete the statements using <, > or =

$\frac{3}{5}$ < $\frac{3}{4}$

$\frac{10}{11}$ > $\frac{10}{13}$

$\frac{6}{7}$ > $\frac{6}{8}$

$\frac{37}{40}$ < $\frac{37}{14}$

3 Explain how you know $\frac{5}{3}$ is greater than $\frac{8}{9}$ without drawing a bar model or doing any calculations.

$\frac{5}{3}$ is greater than one whole and $\frac{8}{9}$ is less than one whole.

4 Complete the statements with a fraction with the same numerator. For example

$\frac{4}{7}$ > $\boxed{\frac{4}{8}}$

$\frac{8}{13}$ < $\boxed{\frac{8}{12}}$

$\frac{6}{7}$ < $\boxed{\frac{6}{6}}$

$\boxed{\frac{3}{99}}$ > $\frac{3}{100}$

Year 4

Comparing fractions (2)

Name _____

1 Complete the sentence using **greater** or **less** to compare the fractions.

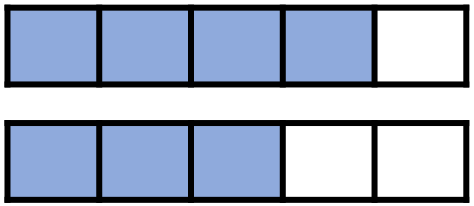

$\frac{4}{6}$ is greater than $\frac{3}{6}$

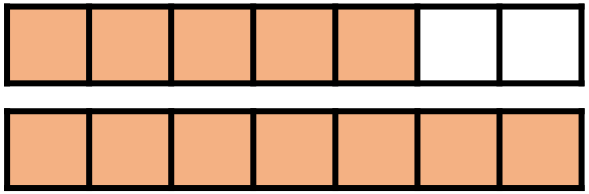

$\frac{5}{7}$ is less than $\frac{7}{7}$

2 Complete the statements using <, > or =

$\frac{2}{5}$ < $\frac{3}{5}$

$\frac{11}{13}$ > $\frac{10}{13}$

$\frac{6}{8}$ > $\frac{1}{8}$

$\frac{37}{40}$ < $\frac{38}{40}$

3 Complete the statements with a fraction with the same denominator. For example

$\frac{4}{7}$ > $\frac{3}{7}$

$\frac{8}{13}$ < $\frac{9}{13}$

$\frac{6}{7}$ < $\frac{7}{7}$

$\frac{4}{100}$ > $\frac{3}{100}$

4 Dora says "I know that $\frac{2}{3}$ is greater than $\frac{1}{4}$ without doing any working out."

How do you think Dora has compared the fractions? $\frac{2}{3}$ is greater than $\frac{1}{2}$ and $\frac{1}{4}$ is less than $\frac{1}{2}$