Think together

1 Which is heavier? Which is lighter?

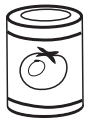 is down and 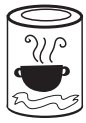 is up.

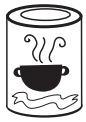 is _____ than 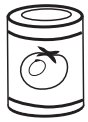 .

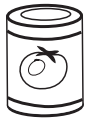 is _____ than 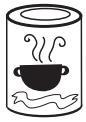 .

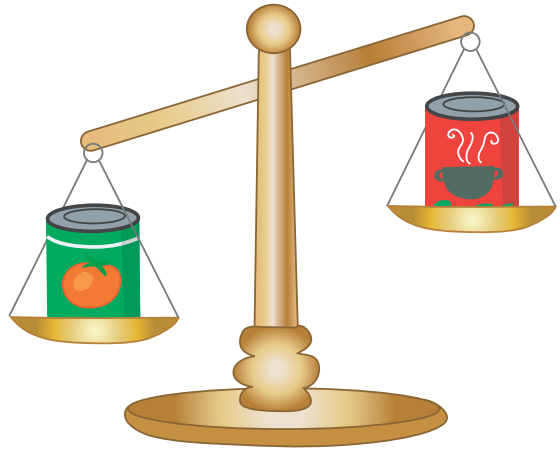

2 Which items are lighter than 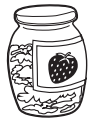 ? Which items are heavier?

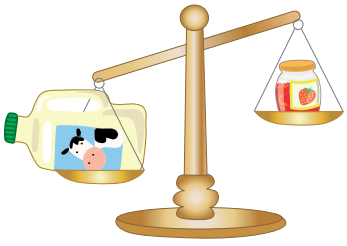

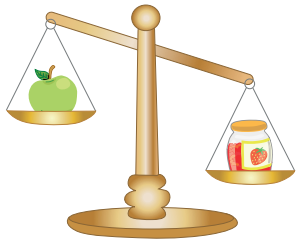

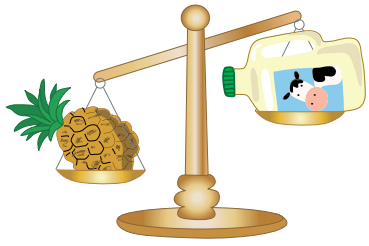

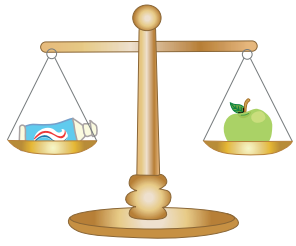

_____ < 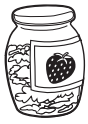 > _____

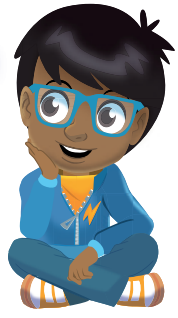

One scale is **balanced**.
I can't see which item is heavier!

CHALLENGE

3 Who is correct?

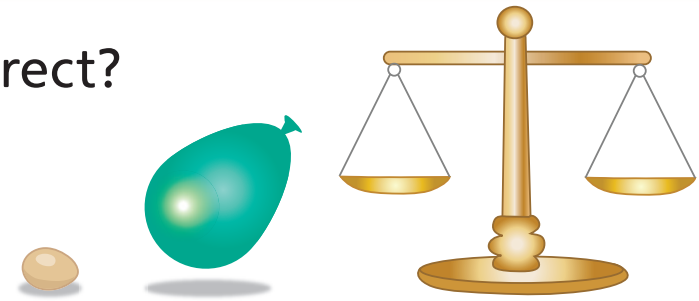

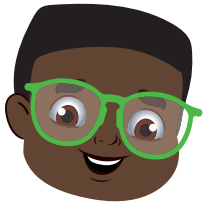

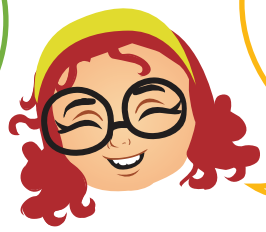

Sam

The balloon will go down because it is bigger.

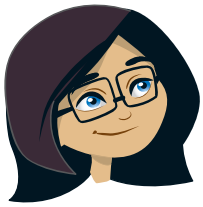

Katie

They will be equal because they are the same shape.

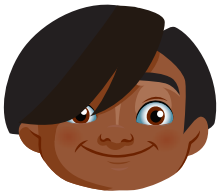

Maria

The balloon will go up because it is lighter.

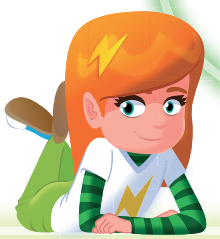

Hassan

The egg will go down because it is lighter.

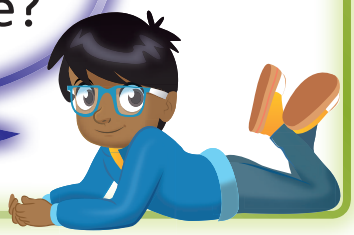

I think the bigger items are heavier.

Is that always true?

→ Practice book 1B p104